EdShop.org.au

EdShop Maths Worksheet MP -- 03 19

Student Name: _____

Grade:_____ **Date:**_____

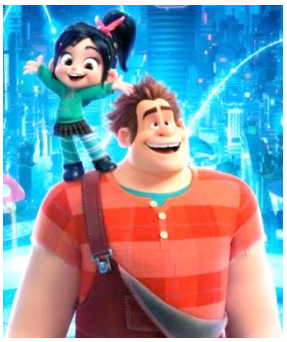

1.

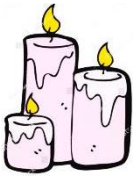

The movie "**RALPH BREAKS THE INTERNET**" was released in 2018, six years after the first "Ralph" movie, called "**WRECK-IT-RALPH**" came out. So, in what year was Wreck-it-Ralph released?

2.

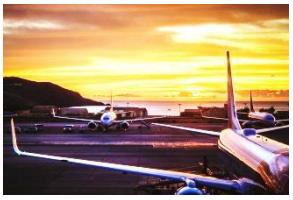

To celebrate Valentine's Day on February 14th, Pete's dad bought 3 perfumed candles. Each candle cost $2. How much change did he get from a $20 note?

3.

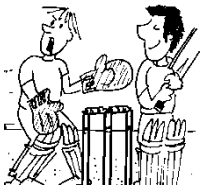

At Sydney airport, there is a curfew overnight, during which no planes can take off or land. This is to allow people living close to the airport to have quietness to sleep. The curfew begins at 11 pm and lasts for 7 hours. At what time is the curfew lifted?

4.

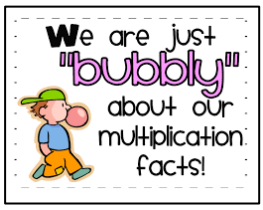

In the cricket Test Match, Sri Lanka made 215 runs in the first innings and 149 in the second. Australia made 730 runs altogether in both its innings. By how many runs did Australia win?

5.

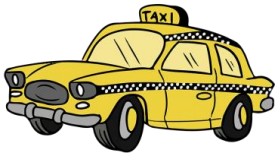

The **PRODUCT** of two numbers is 42. If one of those numbers is 14, what is the other number?

6. A taxi leaves an airport and travels 1 kilometre north, 3 kilometres west, 1 kilometre north, and 3 kilometres east. How many kilometres is the taxi from the airport now, "as the crow flies"?

7. Two TV morning shows are fighting for ratings at the moment. "**TODAY**" on channel 9 had 177,000 viewers last Wednesday. On that same day, "**SUNRISE**" on channel 7 had 301,000 viewers. What was the **SUM** of those viewer numbers, and what is the **DIFFERENCE** between them?

8. The TV program "**MY KITCHEN RULES**" had a TV audience of 816,000 on one night last week. At the same time, Channel 10s "**I'M A CELEBRITY . . .**" had 676,000 viewers. How many MORE viewers did "MKR" have than "Celebrity"?

9.

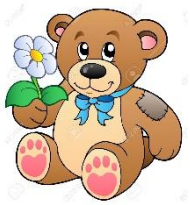

Jenny has 6 cuddly toys. Her friend Tanya has twice as many. How many cuddly toys do the two girls have in total?

10. **Open-ended Question**: Ray has 3 shapes in a box. Altogether the shapes have 11 straight sides. What might those shapes be?

© All rights reserved. Permission to copy these worksheets STRICTLY reserved for subscribing teachers & schools only.